Mind Workout

Date: _____

Sam has some toys.
He wants to draw a pictogram to show the number of toys he has.

Sam has 20 toy cars.
He has 70 toys altogether.

Based on the information above, complete the pictogram below and fill in the blank.

Number of Toys

cars	▲ ▲ ▲ ▲
action figures	▲ ▲ ▲ ▲
guns	▲ ▲
building sets	▲ ▲ ▲
yoyos	▲
Each ▲ stands for 5 toys.	