Review 11

1 Circle the vertices on the shapes and complete the table.

	shape	number of vertices	number of sides	Is it symmetrical?
(a)	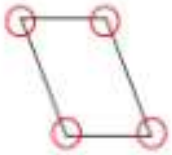	4	4	No
(b)	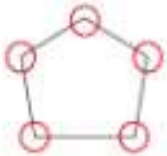	5	5	Yes

2 Are the shapes below symmetrical?
Answer with yes or no.

	shape	Is it symmetrical?
(a)	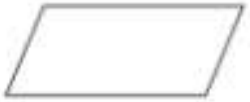	No
(b)	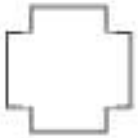	Yes

3

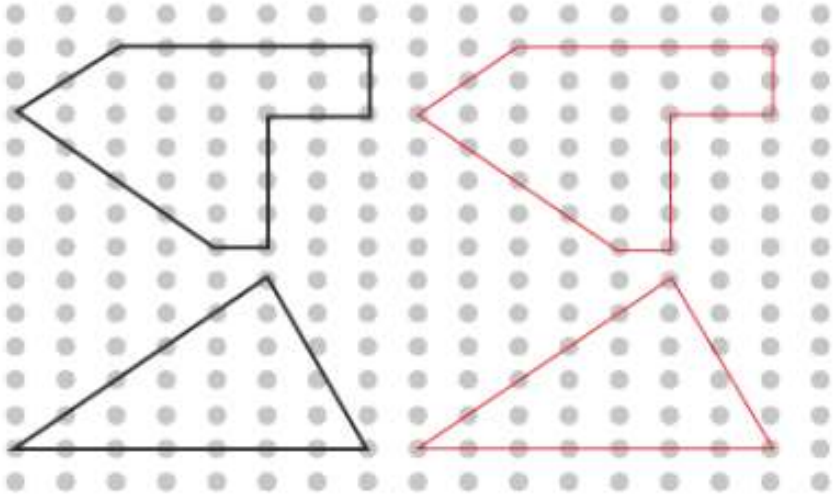

Copy the figures on the dot grid below.

4

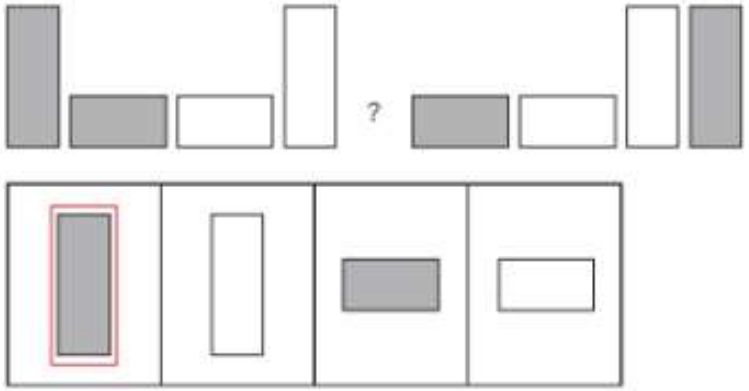

What is the missing shape?
Circle the missing shape in the box.

5

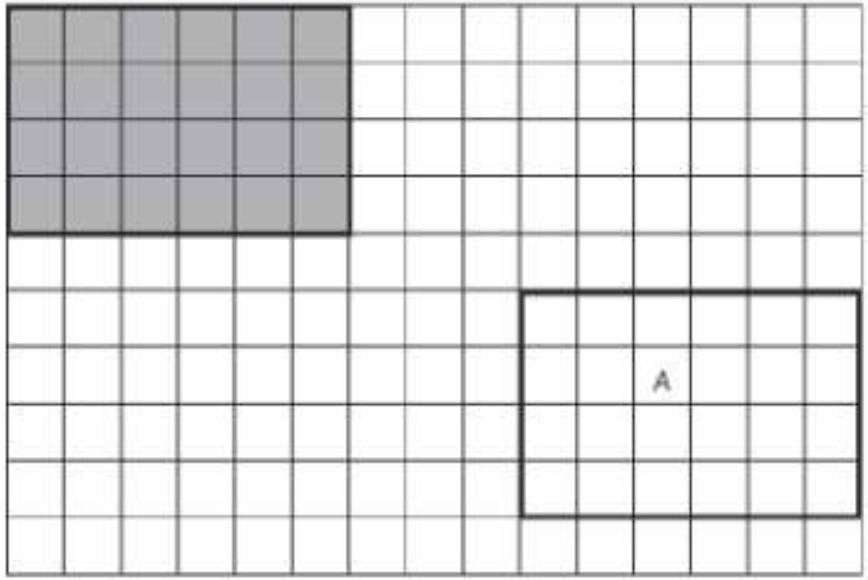

Describe how the shaded rectangle moves to rectangle A and fill in the blanks.

Move 7 steps down and then [9] steps to the right and [2] steps up.

6

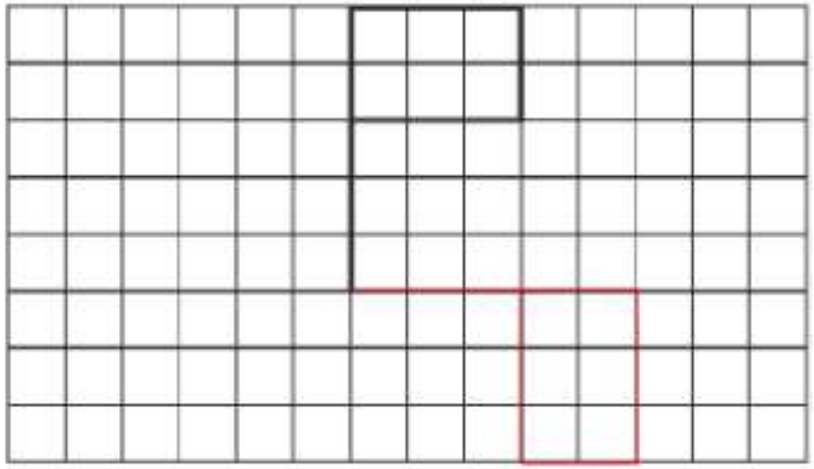

Move the flag below anticlockwise by three-quarters of a turn. Draw the flag at its new position.