Name: _____ Class: _____ Date: _____

Worksheet 3

Describing Three-Dimensional Shapes

1 Name the solid that is formed by folding the flat shapes below.

(a)

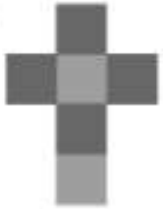

Cube

(b)

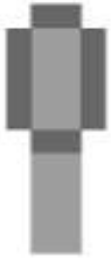

Cuboid

(c)

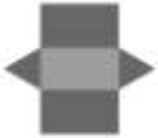

Prism

(d)

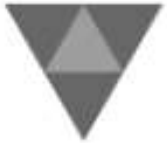

Pyramid

2 Describe the following solids by completing the table.

	name	number of faces	shapes of faces	example
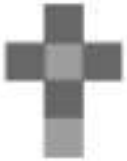	cube	6	square	dice
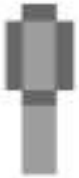	cuboid	6	rectangle	a book
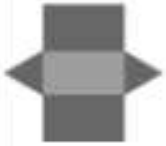	prism	5	rectangle and triangle	a tent
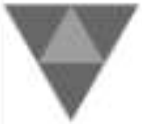	pyramid	4	triangle	a pyramid

3 Name the shape of the shaded flat face on each of the objects below.

object	shape of shaded face
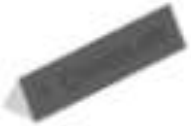	Rectangle
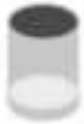	Circle
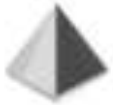	Triangle
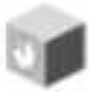	Square
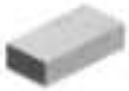	Rectangle